Math
Level A

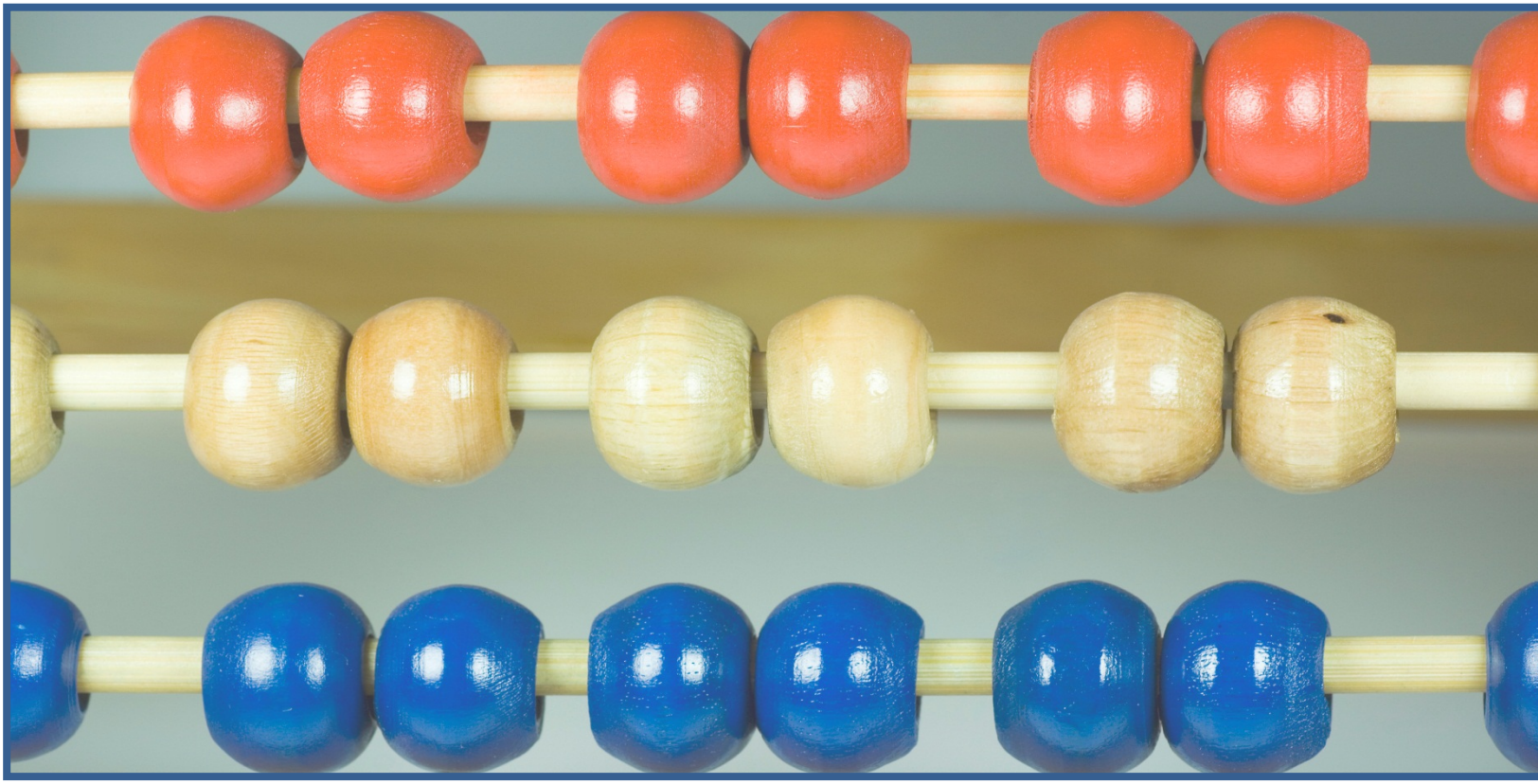

SAMPLE TEST ITEMS

CASAS - Comprehensive Adult Student Assessment Systems

5151 Murphy Canyon Rd., Suite 220, San Diego, CA 92115 858.292.2900

www.casas.org

DIRECTIONS

1. Mark your answers only on the answer sheet. Please do **not** write in the test booklet. Use scratch paper to do your work if needed. Use number 2 pencil only.
2. Try to answer the question. Choose the **one** best answer. If you want to change an answer, be sure to erase the first mark completely. If you don't know an answer, you can go to the next question. Follow the numbers carefully.
3. You may not use a calculator.

Practice 1

$$\begin{array}{r} 89 \\ +\ 57 \\ \hline \end{array}$$

A. 136
B. 146
C. 156
D. 1,316

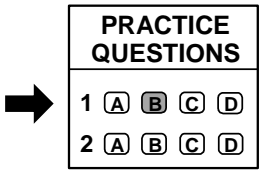

Practice 2

Angela Lee

Day	Hours Worked
Monday	6
Tuesday	5
Wednesday	4
Thursday	7
Friday	8
Saturday	4

On what day this week did Angela work the most hours?

A. Monday
B. Tuesday
C. Thursday
D. Friday

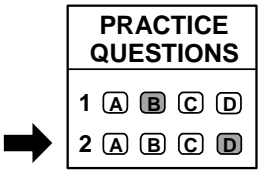

© 2012 CASAS – Comprehensive Adult Student Assessment Systems. All rights reserved.

1.
$$\begin{array}{r} 364 \\ -\ 78 \\ \hline \end{array}$$

A. 284
B. 286
C. 294
D. 386

2.

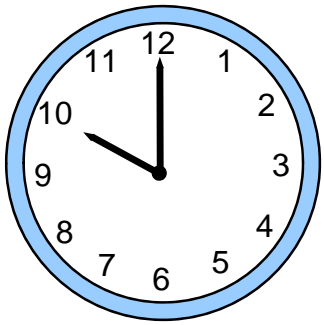

What time is it?

A. 10:00
B. 10:12
C. 12:00
D. 12:10

© 2012 CASAS – Comprehensive Adult Student Assessment Systems. All rights reserved.

SELMORR TIRES	
Brand	**Price**
Ariga	$56.95
Betrax	$62.95
Camwell	$65.95
Delron	$58.95
Emexar	$49.95

3. Which of these tires is the most expensive?

   A. Ariga
   B. Betrax
   C. Camwell
   D. Delron

4. Jason paid $6.47 for lunch. What change should he get back from a $10 bill?

   A. $3.53
   B. $3.63
   C. $4.53
   D. $4.63

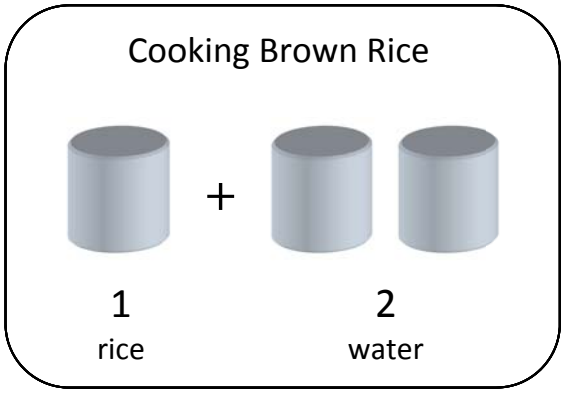

5. The picture shows how many cups of rice and water to use for cooking brown rice. How many cups of water are needed for 3 cups of rice?

   A. 3
   B. 4
   C. 5
   D. 6

© 2012 CASAS – Comprehensive Adult Student Assessment Systems. All rights reserved.